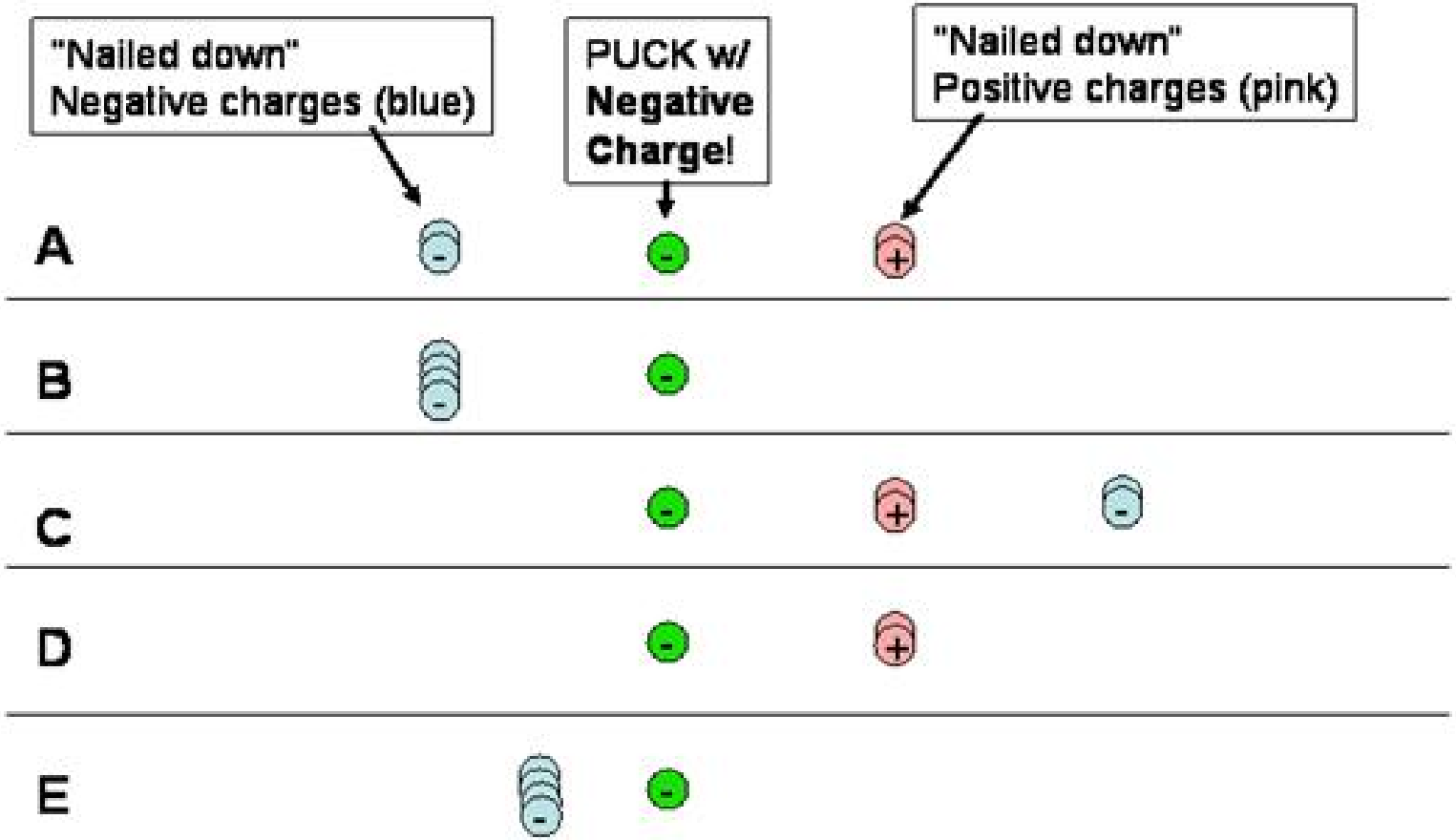

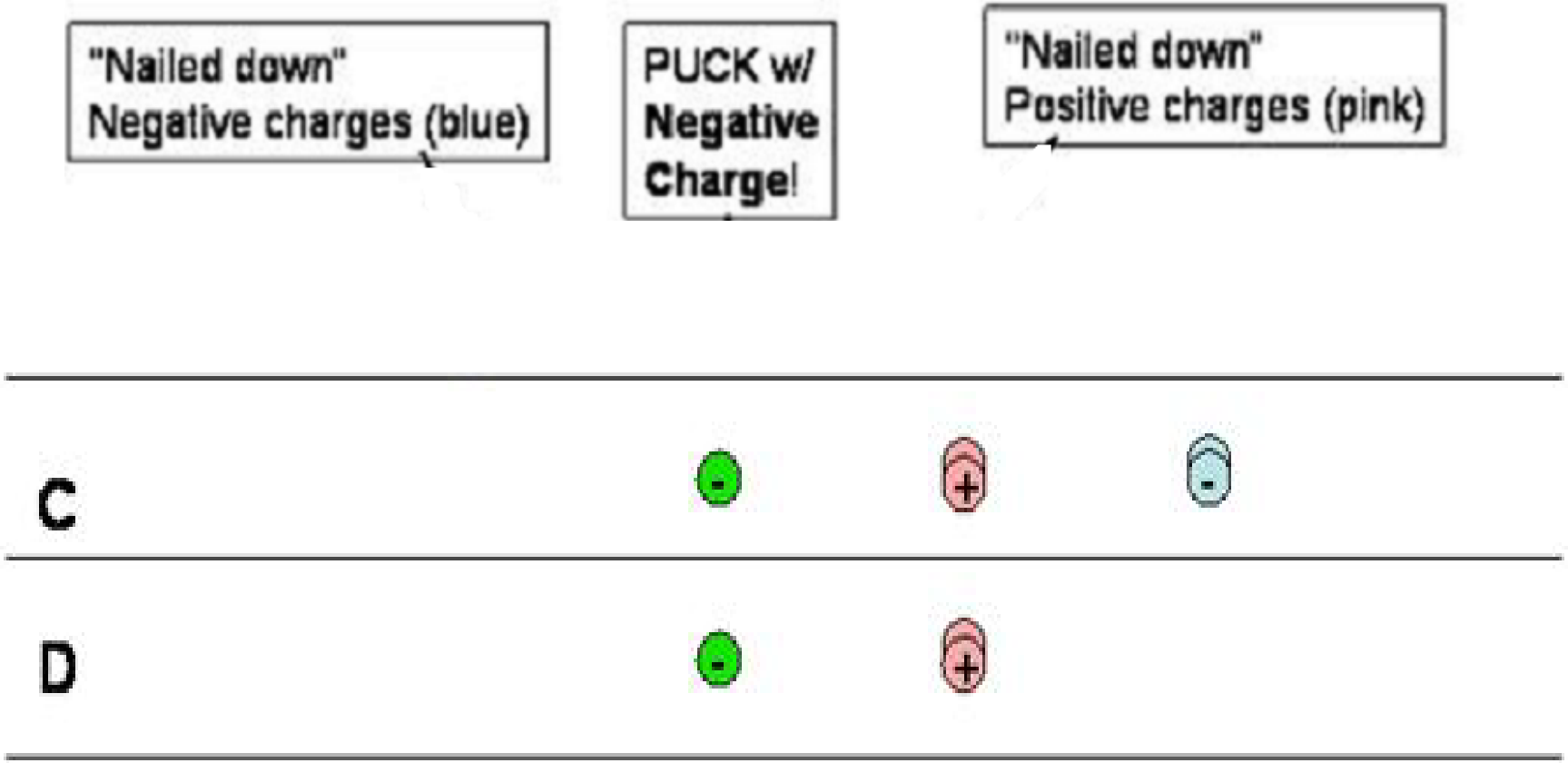

All of the pucks feel a force to the right.

A. True B. False

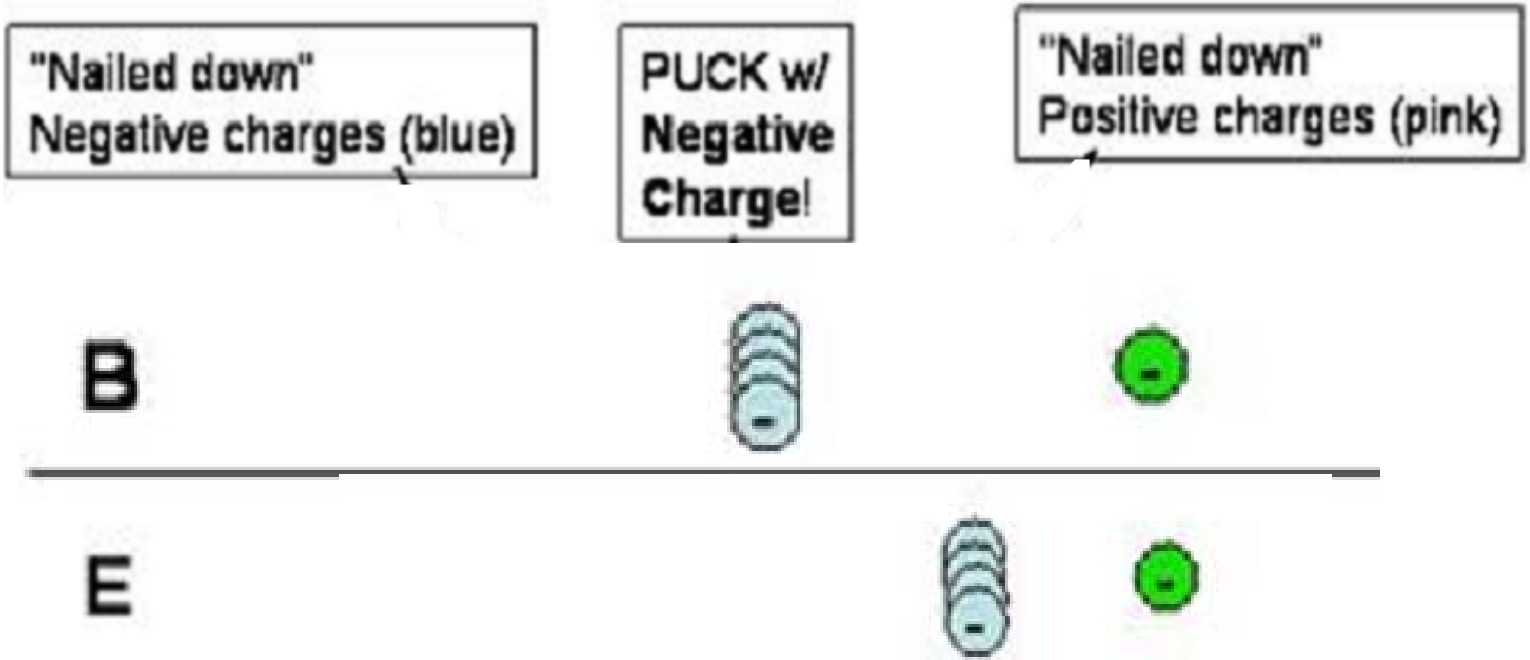

The puck in C feels a greater force to the right than the puck in D.

A. True B. False

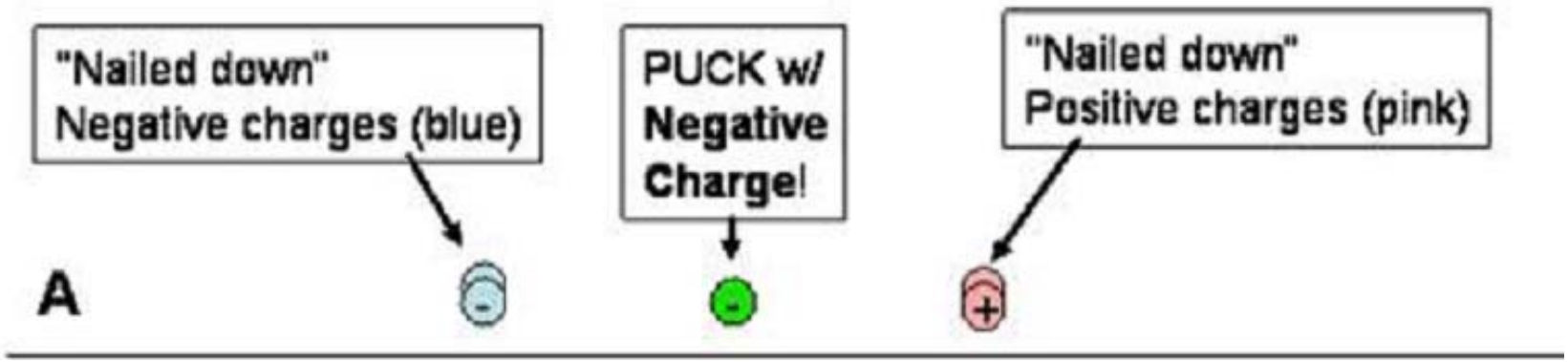

The puck in E feels a force to the right that is four times greater than that felt by the puck in B.

A. True B. False

The net force on the puck in A is zero.

A. True B. False

For which of these choices is puck most likely not to move?

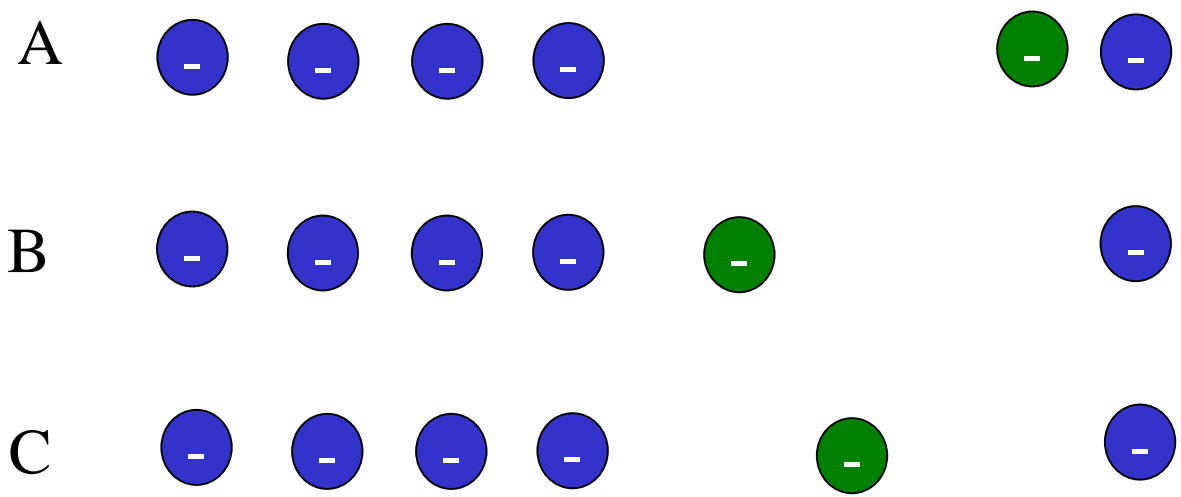

Answer A Look at forces from each charge and add them up

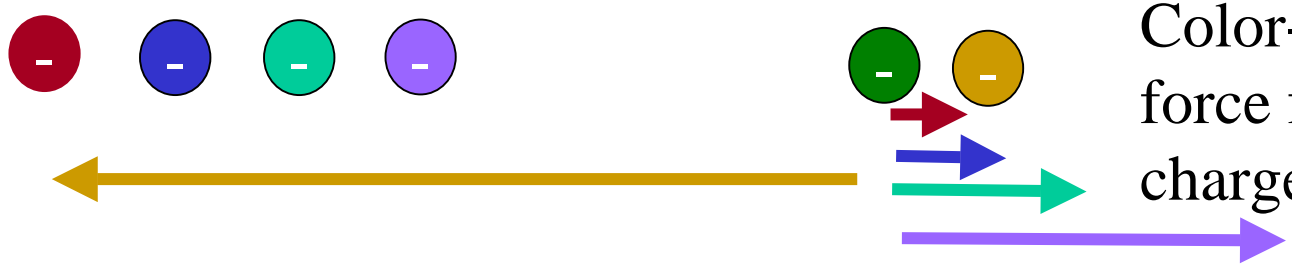

A

Color-code force from each charge.

If we put bunch of electrons in a box. They will

a. clump together.

b. spread out uniformly across box.

c. make a layer on walls.

d. do something else.

Which one would help explain why a charged balloon sticks to a wall.

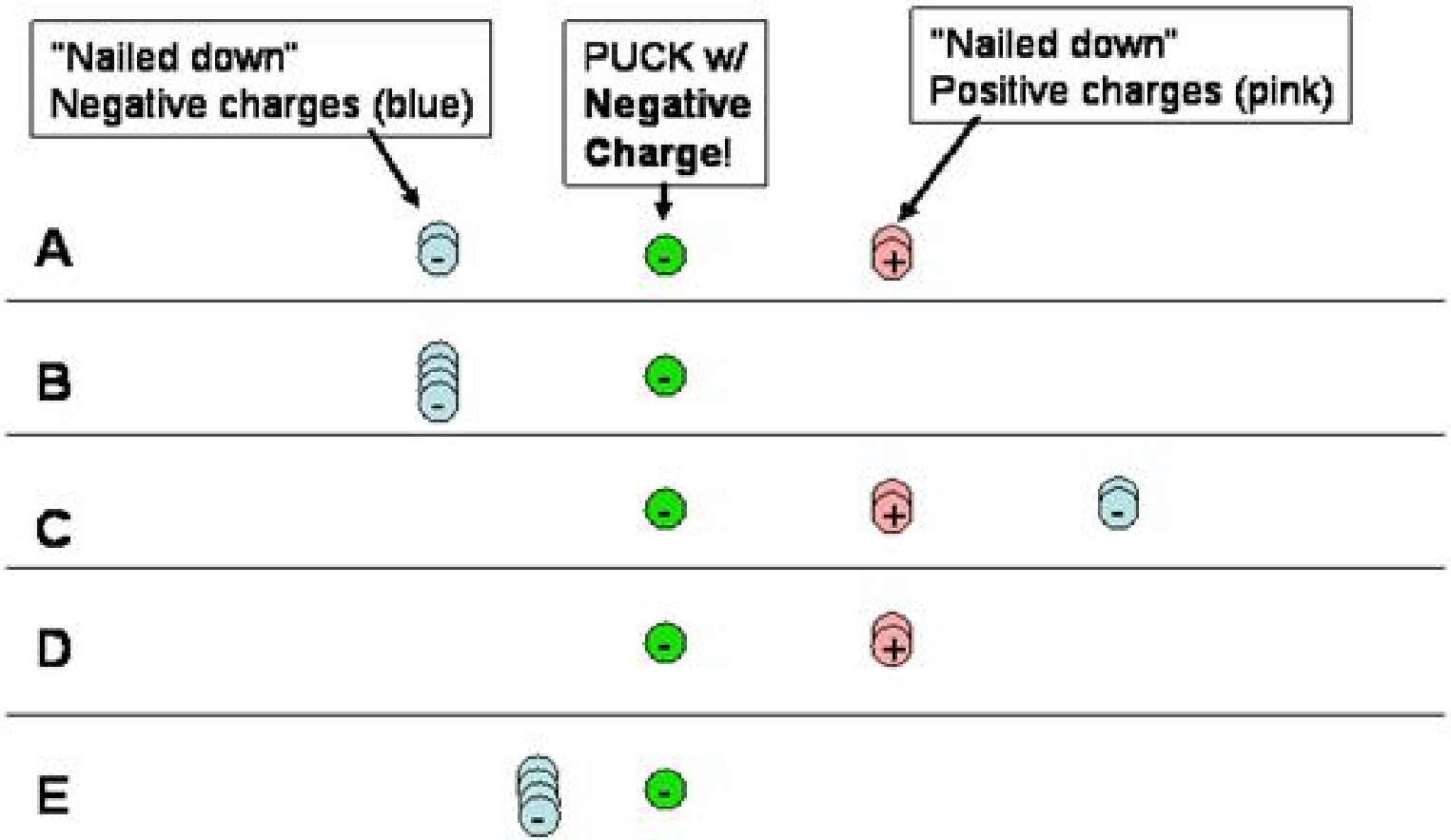

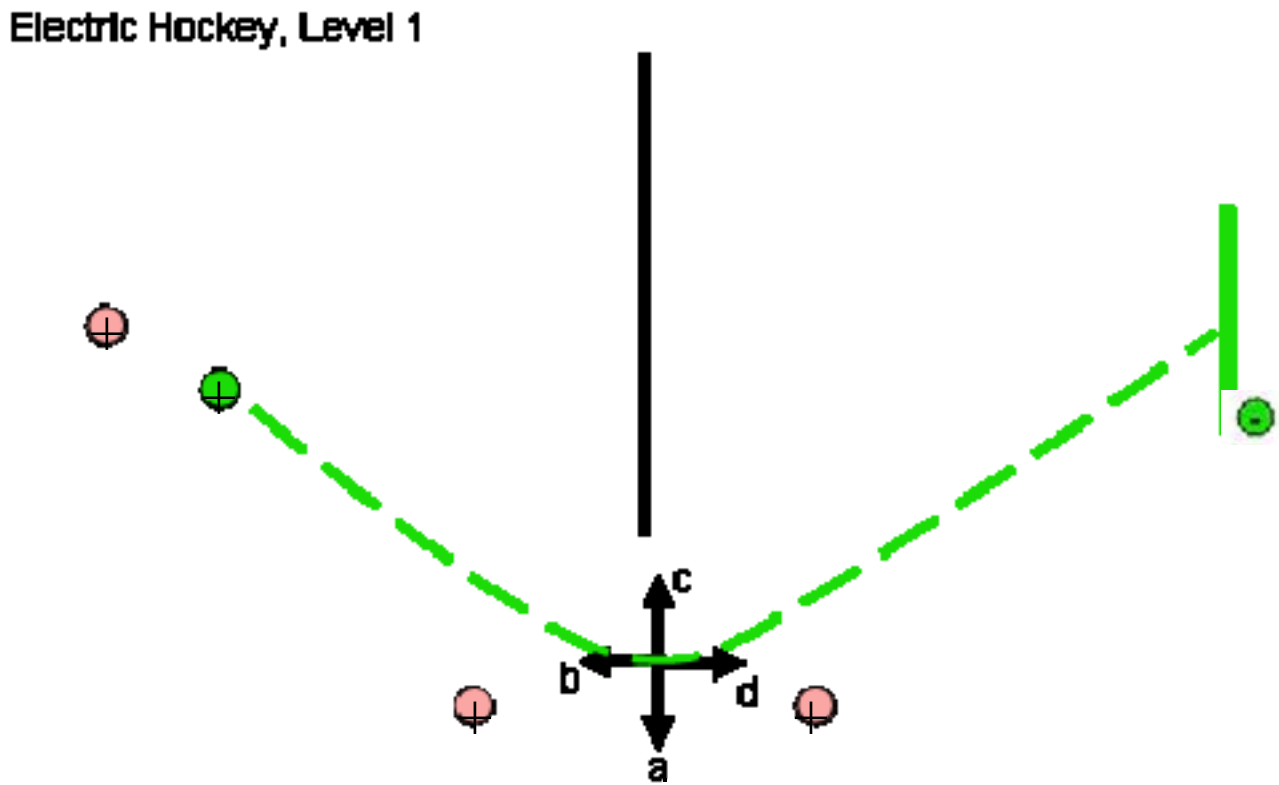

Which arrow best represents the direction of acceleration of the puck as it passes by the wall ?

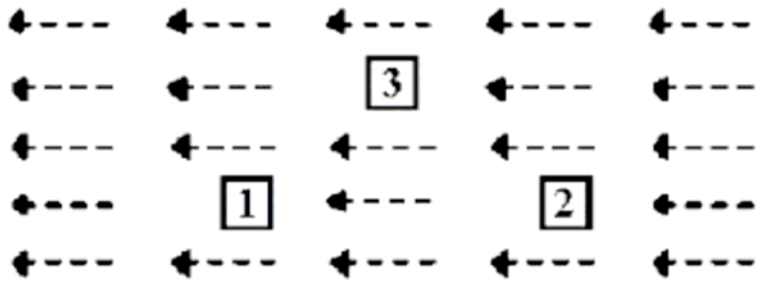

A positive charge might be placed at one of three different locations in a region where there is a uniform electric field, as shown.

How do the electric force, F, on the charge at positions 1, 2, and 3 compare?

1. F is greater at 1.
2. F is greater at 2.
3. F is greater at 3.
4. F is zero at all three places.
5. F at all three positions is the same but not zero.

When a positive charge
is released from rest
in a uniform electric field,
it will

1. remain at rest in its initial position.
2. move at a constant acceleration.
3. move at a constant velocity.
4. move with a linearly changing acceleration.
5. you can't tell from the information given